MAE140 Linear Circuits (for non-electrical engs)

Topics covered

- Circuit analysis techniques
  - Kirchoff's Laws – KVL, KCL
  - Nodal and Mesh Analysis
  - Thévenin and Norton Equivalent Circuits
  - Resistive circuits, RLC circuits
  - Steady-state and dynamic responses
    - Impulse and step responses Laplace transforms
  - Sinusoidal steady-state response
- Circuit design techniques
  - Active circuit elements – dependent sources and operational amplifiers
  - Feedback basics
  - Signal filtering – if we get time

What do I expect you to know?

- Prerequisites
  - Mathematics 21D or 20D (some are doing this concurrently)
    - Solution of sets of linear equations
      - $Ax=b$ equations for vector x given matrix A and vector b
    - Solution of constant coefficient linear ordinary differential equations
      - Laplace transform introduction
      - Initial conditions and forced response
    - Complex analysis
      - Numbers, arithmetic, poles, zeros
  - Physics 2B
    - Behavior of circuit elements: R, L and C
      - Underlying physical principles

Why should you be excited about MAE140?

Linear circuits are exceptionally well described by simple and powerful mathematics

The quality of concordance between measured physical behavior and mathematical description is amazing

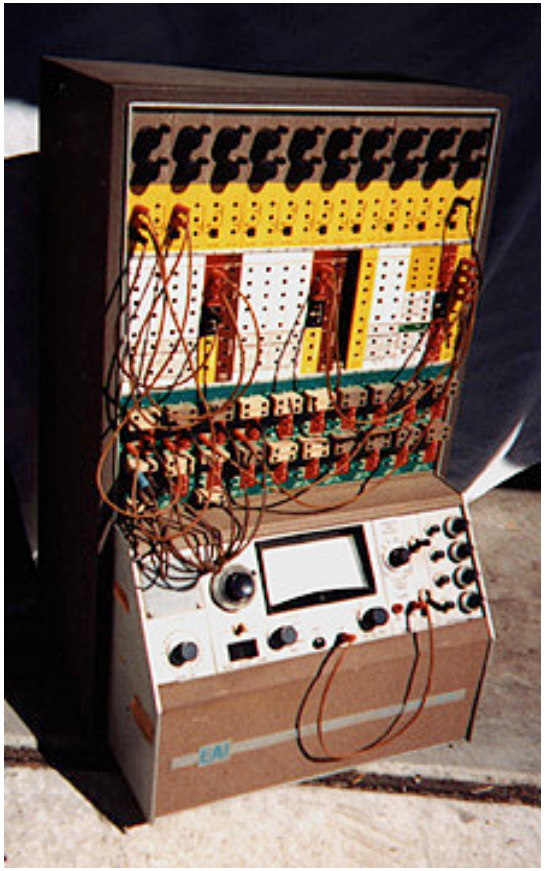

This is an analog computer from around 1963
It was used to solve nonlinear ODEs via analog circuitry
It contained: about 20 integrators based on valves or transistors, some nonlinear function blocks using diodes, comparators
This was the state of the art for much physical system simulation
It relies on ideas underpinning MAE140
The tools of MAE140 are immediately useful in design

Why should you still be excited about MAE140?

The *front and back ends* of your digital cell phone are comprised of analog circuits

- This is pretty much true of all *digital* technology

Why does the stagecoach wheel appear to rotate backwards?

- Aliasing
  - A high frequency masquerading as a low frequency

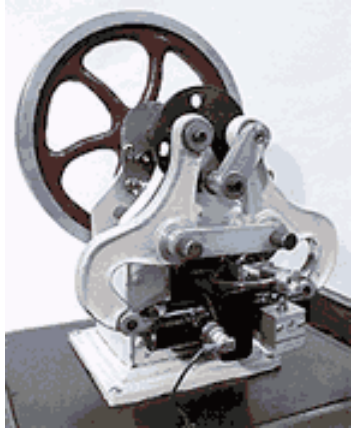

- Anti-aliasing filters MUST be used in all sampled data systems

After MAE140 you will be able to start designing such anti-aliasing filters

- The real thing!

Why should you still be excited about MAE140?

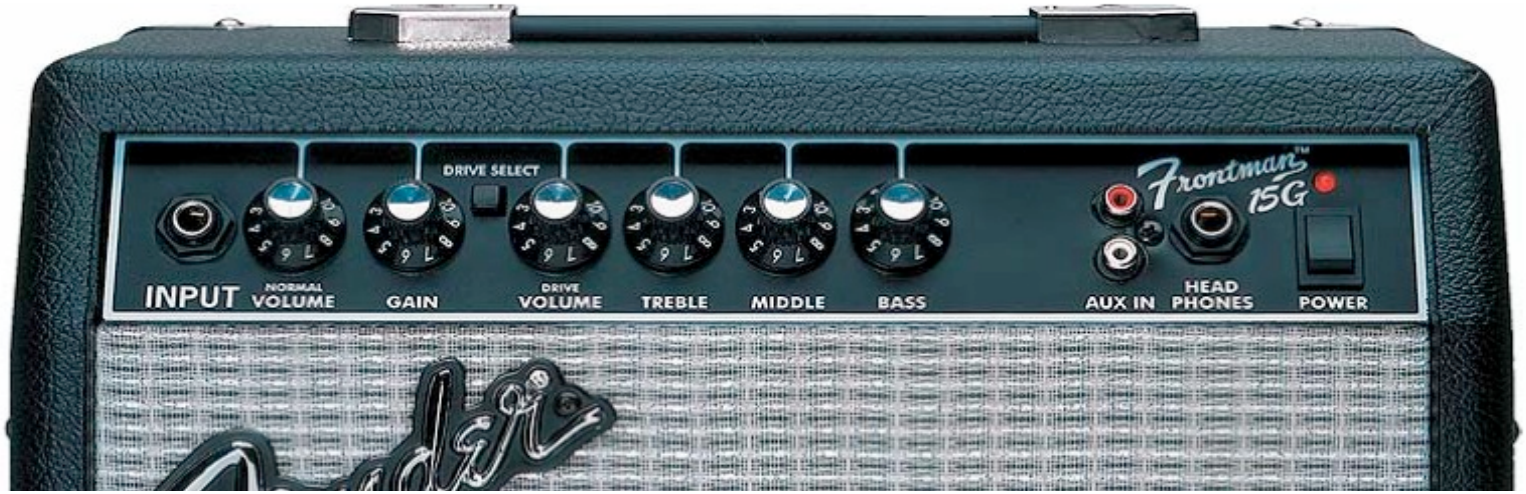

You will learn how these knobs and plugs work:

We will not have time to cover this one:

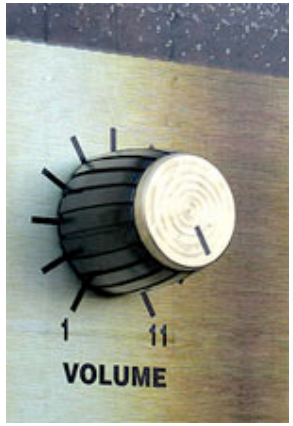

Circuit variables (T&R Chap 1)

Charge and Energy

-1 coulomb (C) = 6.25×10^{18} electrons' charge

$$q$$

1 ampere (A) = 1 coulomb/second

$$i = \frac{dq}{dt}$$

Current is a measure of charge passing

Direction of flow is of positive charge

This is important for understanding some devices

Voltage/potential difference/electromotive force/tension

Voltage measures the energy gained by a charge

1 joule(J)/coulomb = 1 volt (V)

$$v = \frac{dw}{dq}$$

Voltage is measured between two points (potential difference)

This is akin to gravitational potential and fluid flow or temperature and heat flow

Circuit variables (contd)

Power is the rate of energy change per unit time $p = \frac{dw}{dt}$ watts (W)

Note the chain rule $p = \left(\frac{dw}{dq}\right)\left(\frac{dq}{dt}\right) = vi$

The instantaneous electrical power associated with a voltage and a current flow is given by the product $v \times i$

Passive sign convention

Power is positive when a device absorbs power

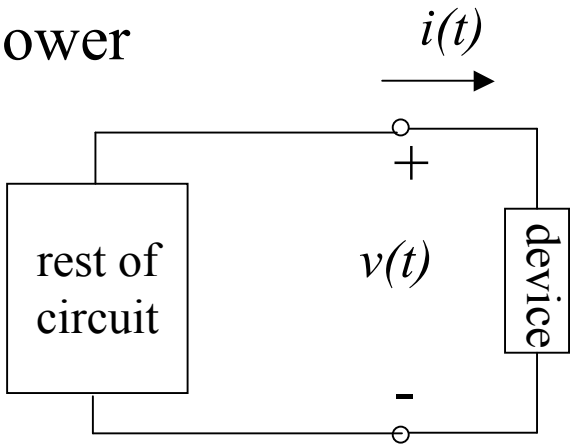

Signs are measured as illustrated

Voltage is applied (across)

and current results (into) or vice versa

Note that $v(t)$ or $i(t)$ can be negative

This just defines the sense

In the illustration the current into the device is the negative of that into the rest of the circuit

An example

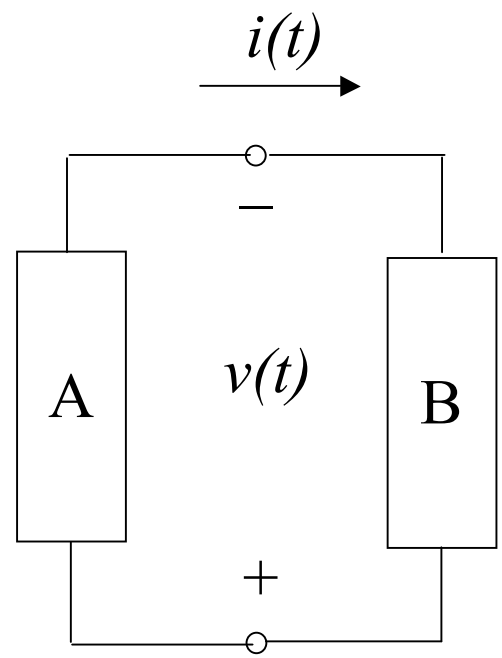

The figure at right depicts the circuit inside my flashlight

- The devices are the battery and the lamp
- A voltmeter reads $v(t)$ is 12V
- An ammeter reads $i(t)$ is –1.5A

Which device is the battery and which is the lamp? How much power is being consumed by the lamp?

Using the passive sign convention

The power absorbed by device A is 12×-1.5 W = -18 W

A is the battery and B is the lamp, which consumes 18W

Circuit variables (contd)

Ground

Because all voltages are measured between two points, there is no absolute voltage - it is a potential

In circuits we often refer all voltages of points as being relative to a fixed point or *ground* voltage

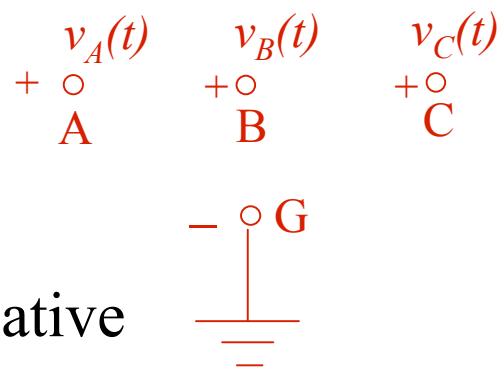

This is depicted via the symbol

The terms v_A etc mean the voltage at A relative to G

This is like referring heights relative to sea level

Gravity is also a potential

Check out the elevator buttons in the Math & App Phys Building!

Circuit variables (contd)

A *circuit* is a collection of interconnected electrical devices

For us:

All electromagnetic interactions in the circuit take place within the devices (This is a *lumped-parameter* circuit)

The circuit devices are connected together by wires which are ideal

They have the same voltage at both ends instantaneously

They propagate current without loss instantaneously

They may be stretched arbitrarily without changing properties

All circuit devices have at least two terminals and are assumed not to accumulate charge – current in equals current out

A *node* is the junction of terminals of two or more devices

A *loop* is a closed path formed by tracing thorough an ordered sequence of nodes without passing through any node more than once

Circuit variables

The important physical circuit variables are currents into and voltages across circuit elements and their associated power consumption or production.

Circuit analysis consists of solving for the circuit variables in a given circuit

Circuit design or *synthesis* consists of constructing a circuit whose circuit variables exhibit a specified behavior

The *topology* of a circuit is the key structure

- It can be stretched and wrapped around without changing circuit variables
  - Nodes can be stretched and shrunk to cover many terminals

Circuit Topology

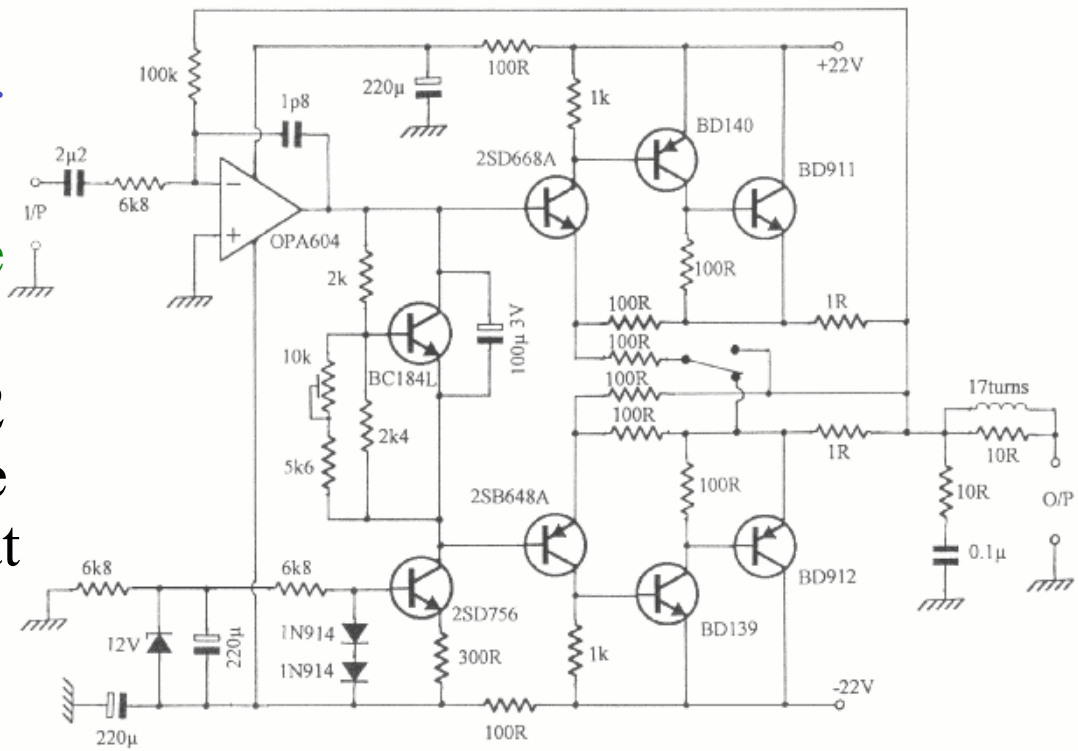

This is the circuit diagram of an audio amplifier

It shows the relationship between parts but not their actual physical location

The ground/earth is likely the chassis or case

The output transistors BD912 and BD911 will need to be attached to an external heat sink

The op-amp OPA604 will be board mounted

The volume control needs to be accessible

Circuit Topology – high power amplifier with complementary HEXFETS

Circuit Diagram

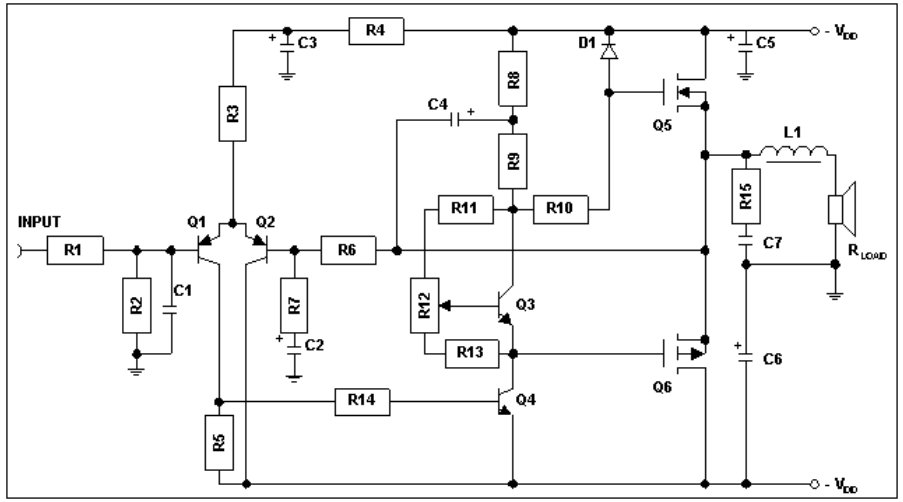

Circuit Board Layout

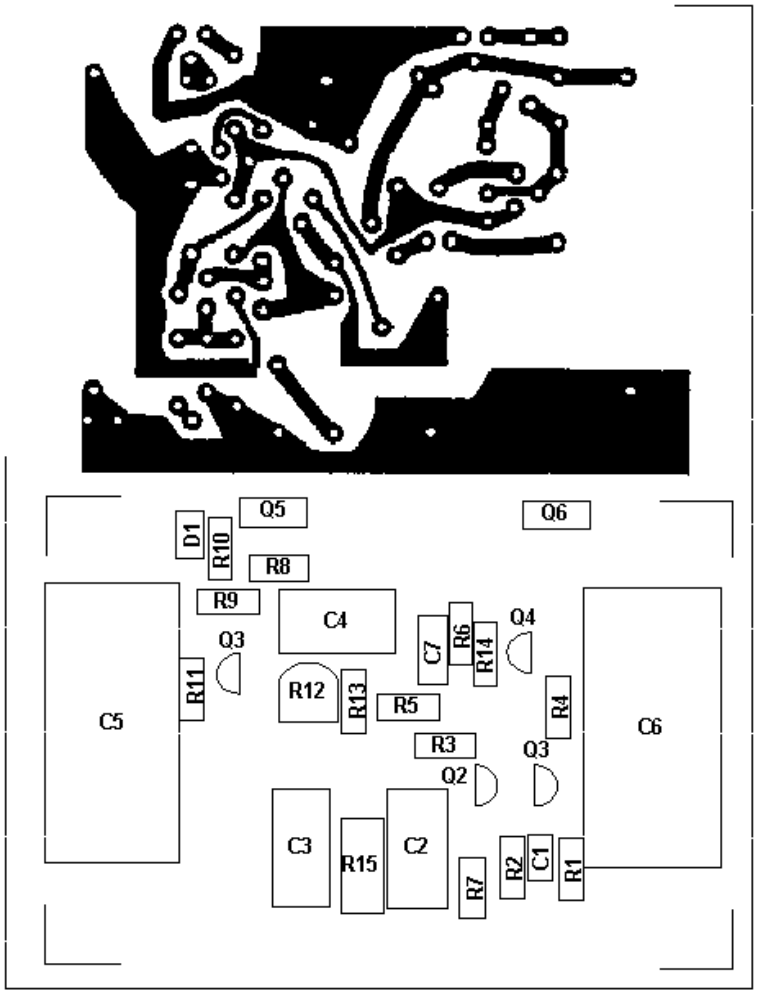

Figure 2. Amplifier Printed Circuit Board Layout

HEXFET – power MOSFET
from International Rectifier

Basic Circuit Analysis (T&R Chap 2)

Kirchoff's Current Law (KCL)

The algebraic sum of currents entering a node is zero at every instant

- This is a restatement of the principle of conservation of charge
- Alternatively, but not so nice,

The sum of currents entering a node is equal to the sum of currents leaving a node at every instant

- KCL provides linear constraints between the currents in a circuit

In a circuit containing a total of N nodes there are only N-1 independent KCL connection equations

T&R Exercise 2-1 p 22

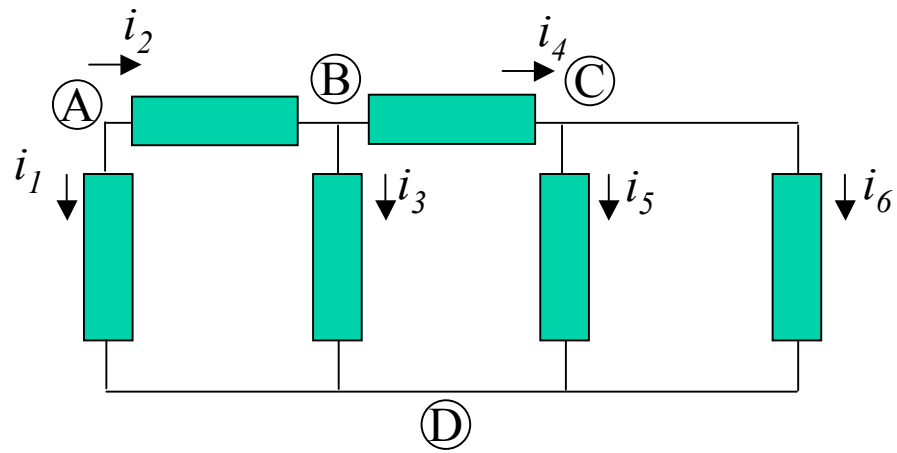

Write KCL at nodes *A, B, C, D*

Node A: $-i_1 - i_2 = 0$

Node B: $i_2 - i_3 - i_4 = 0$

Node C: $i_4 - i_5 - i_6 = 0$

Node D: $i_1 + i_3 + i_5 + i_6 = 0$

If i_1=–1mA, i_3=0.5mA, i_6=0.2mA, find the rest

i_2=1mA

i_4=0.5mA

i_5=0.3mA

$$\begin{pmatrix} -1 & -1 & 0 & 0 & 0 & 0 \\ 0 & 1 & -1 & -1 & 0 & 0 \\ 0 & 0 & 0 & 1 & -1 & -1 \\ 1 & 0 & 1 & 0 & 1 & 1 \end{pmatrix} \begin{pmatrix} i_1 \\ i_2 \\ i_3 \\ i_4 \\ i_5 \\ i_6 \end{pmatrix} = \begin{pmatrix} 0 \\ 0 \\ 0 \\ 0 \end{pmatrix}$$

Note that we have 4 nodes

But only 3 independent currents

Kirchoff's Voltage Law (KVL)

The algebraic sum of voltages around a loop is zero at every instant

This is really a restatement of voltage as a potential, effectively a statement of the principle of conservation of energy

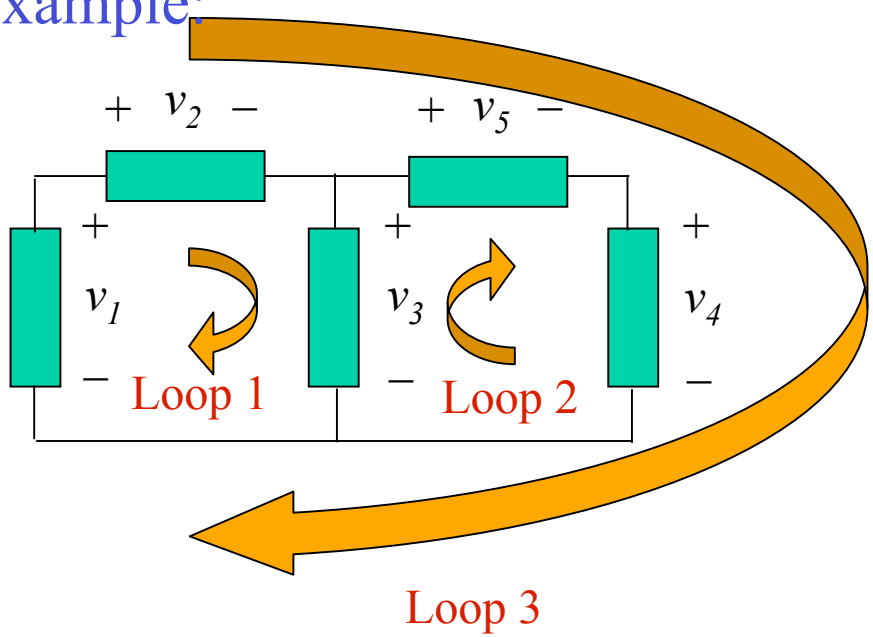

Example:

$$\text{Loop}1: -v_1 + v_2 + v_3 = 0$$

$$\text{Loop}2: -v_3 + v_4 + v_5 = 0$$

$$\text{Loop}3: -v_1 + v_2 + v_4 + v_5 = 0$$

$$\begin{pmatrix} -1 & 1 & 1 & 0 & 0 \\ 0 & 0 & -1 & 1 & 1 \\ -1 & 1 & 0 & 1 & 1 \end{pmatrix} \begin{pmatrix} v_1 \\ v_2 \\ v_3 \\ v_4 \\ v_5 \end{pmatrix} = \begin{pmatrix} 0 \\ 0 \\ 0 \end{pmatrix}$$

Circuit Analysis

One way to consider the analysis of a circuit (i.e. the computation of the currents in and voltage across the circuit elements) is through the specification of constraints on these variables

- KCL and KVL provide one set of constraints on circuit variables reflecting connection topology
- The *i-v* properties of the devices themselves provide further constraints
  - N nodes and E circuit elements
    - $N-1$ independent KCL relations
    - $E-N+1$ independent KVL relations (number of independent loops)
    - E independent *i-v* characteristics
  - $2E$ circuit variables

If we keep to linear devices then we have linear circuit analysis

- $2E$ Linear algebraic equations for $2E$ variables

Linear Circuit Elements

Linearity in v-i relations

Doubling v doubles i and vice versa $i=\alpha v$

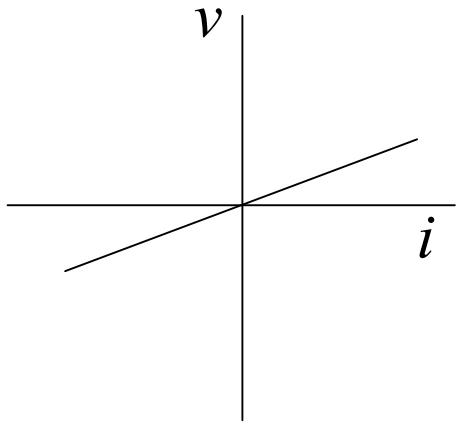

Straight lines in i-v plane

Note that $i=\alpha v+\beta$ describes an *affine* relation

Resistor

$v=Ri$ or $i=Gv$ Ohm's Law

R resistance in ohms (Ω), G conductance in siemens (S)

Power $P=i^2R= v^2/R=v^2G$

A resistor always absorbs power – i-v line has positive slope

This is an instantaneous linear element

We will look at circuit elements with memory like C and L later

Time out puzzle

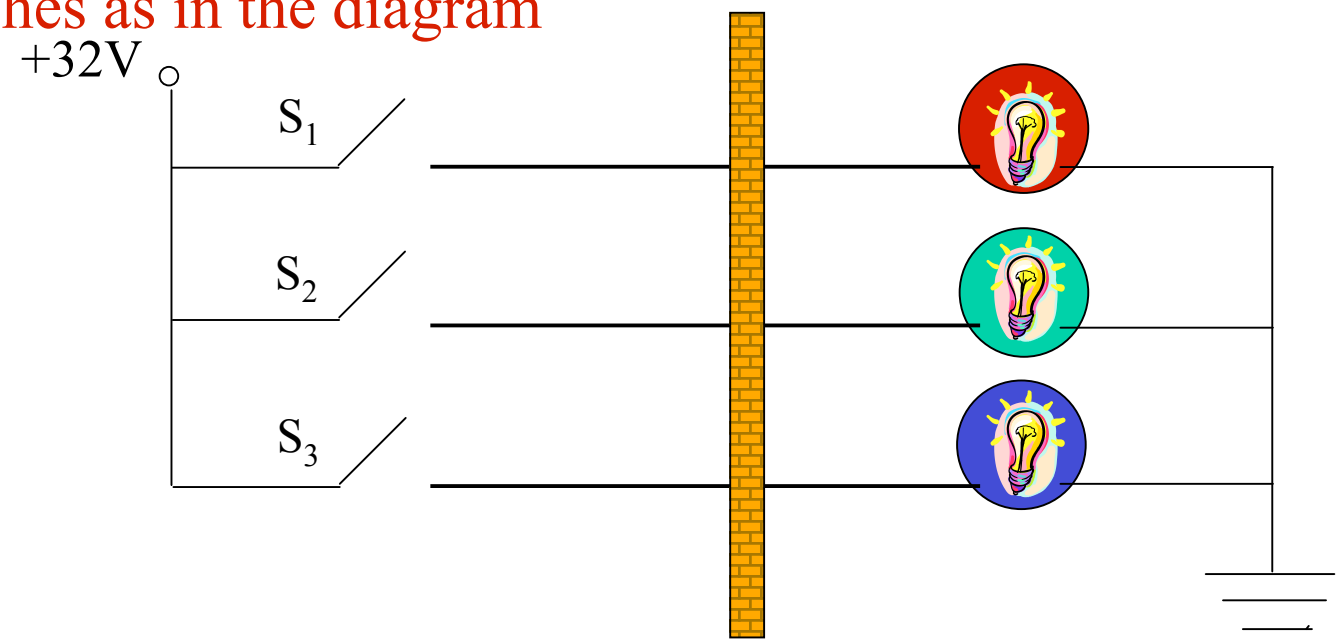

We have three lamps – red, green and blue – connected to three switches as in the diagram

The lamps are outside the switch room and we are alone

What single test can we perform by playing with the switches to determine which switch is connected to which light?

I know of two solutions, one of physicists one of engineers

Linear Circuit Elements (contd)

Independent Voltage and Current Source (IVS and ICS)

IVS $v=v_s$ for any i

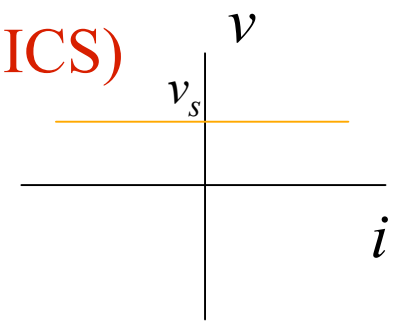

ICS $i=i_s$ for any v

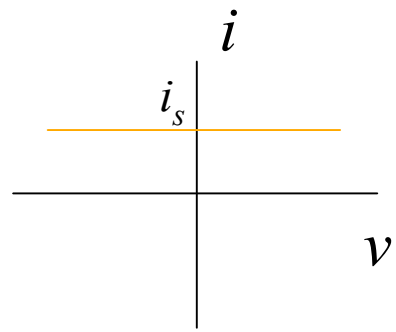

These are affine elements rather than linear. But we admit them here.

Open circuit and short circuit – variants of ICS and IVS resp.

Open circuit $i=0$ for any v Same as $R=\infty$

Short circuit $v=0$ for any i Same as $R=0$

These are truly linear since the curves pass through (0,0)

Switches – either o.c. or s.c.

Example 2-10 (T&R p. 31)

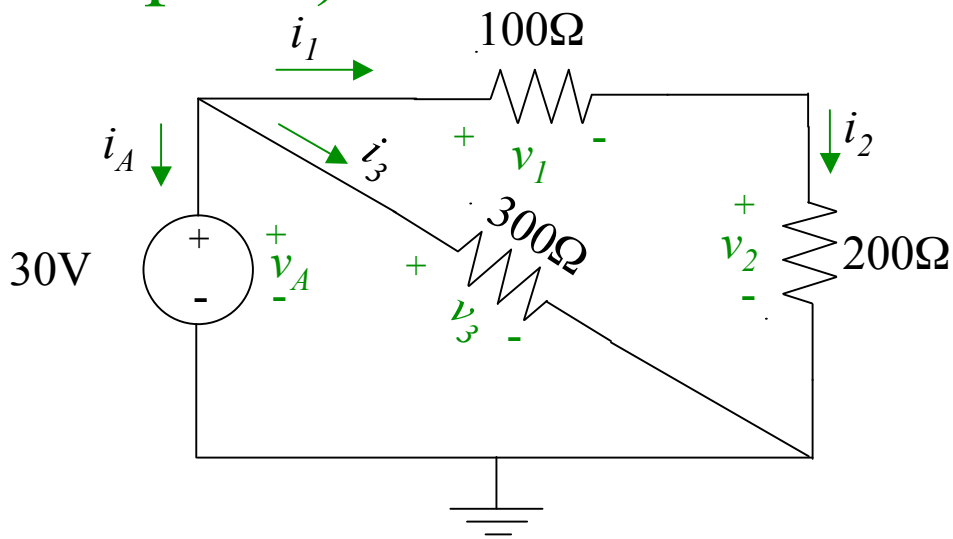

Write a complete set of equations for each element

$v_A=30V;$

$v_1=100i_1;$

$v_2=200i_2;$

$v_3=300i_3;$

Write a complete set of connection equations

$-i_A-i_1-i_3=0;\quad i_1-i_2=0;\quad -30+v_3=0;\quad v_1+v_2-v_3=0;$

Solve these equations for all currents and voltages

$v_A=30V;\quad v_1=10V;\quad v_2=20V;\quad v_3=30V;$

$i_A=-200mA;\quad i_1=i_2=i_3=100mA;$

All you ever wanted to know about resistors …

Resistors are color coded to indicate their value

Black	Brown	Red	Orange	Yellow	Green	Blue	Violet	Grey	White
0	1	2	3	4	5	6	7	8	9

and tolerance

5%	10%	20%
Gold	Silver	Empty

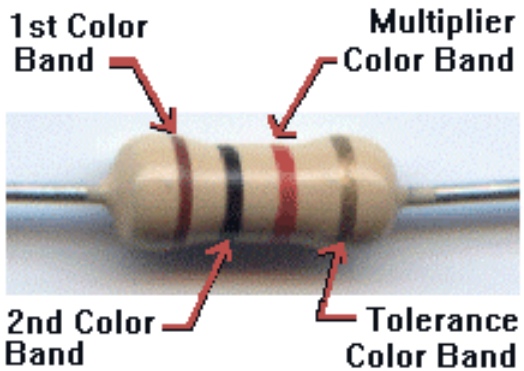

This is a 1KΩ resistor with 5% tolerance

Resistors come at standard values (e.g at 10% tolerance)

1	1.2	1.5	1.8	2.2	2.7	3.3	3.9	4.7	5.6	6.8	8.2	Nominal
.9	1.08	1.35	1.62	1.98	2.43	2.97	3.51	4.23	5.04	6.12	7.38	Lower
1.1	1.32	1.65	1.98	2.42	2.97	3.63	4.29	5.17	6.16	7.48	9.02	Upper

Even more than you ever wanted to know about resistors …

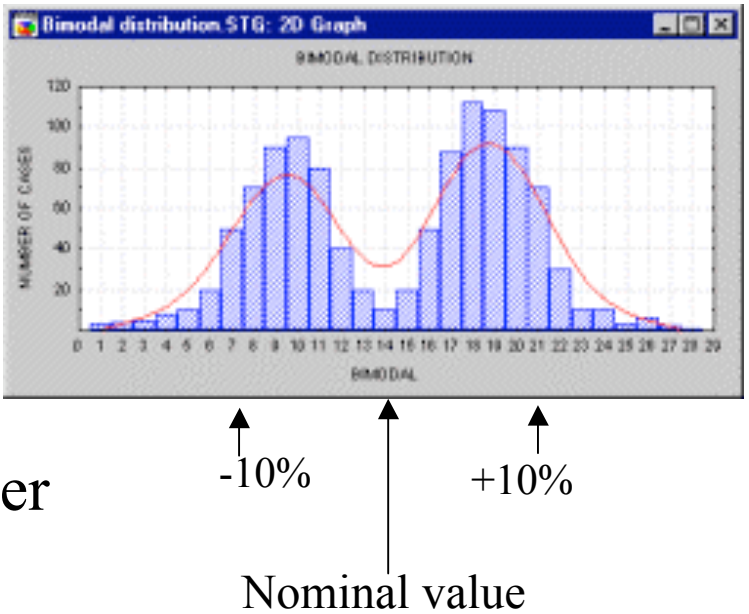

The distribution of resistances

Why should this be so?

How can we get a 258.3Ω resistor?

Keep testing the ones in the box

A really finely tunable potentiometer (variable resistor) – a *trimpot*

A coarsely tunable potentiometer in parallel with a lower *R*

Make one from high precision components

Another important characteristic of *R* is the power rating

Why?